# MACHAKOS UNIVERSITY

University Examinations for 2018/2019 Academic Year

SCHOOL OF AGRICULTURAL SCIENCES
DEPARTMENT OF AGRIBUSINESS MANAGEMENT AND TRADE

**SECOND YEAR SECOND SEMESTER SPECIAL/SUPPLEMENTARY EXAMINATION**

**FOR**

**BACHELOR OF SCIENCE AGRIBUSINESS MANAGEMENT AND TRADE**

**AGB 202 STATISTICS FOR AGRIBUSINESS**

**Date: xxx** **Time: 2hrs**

---

**Instructions:** Answer **Question1** and **ANY TWO** other questions. Statistical tables are annexed.

**Question 1 (30 marks):**

a) Differentiate between the following terms as used in statistics
   i. Type I error and Type II error (2 marks)
   ii. Sampling error and coefficient of variation (2 marks).
   iii. A population and a sample (2 marks)
   iv. A discrete variable and continuous variable (2 marks)
   v. A statistic and a parameter (2 marks)

b) A poultry farmer sold 125 small eggs at Ksh 10 each, 230 medium eggs at Ksh 12 each, and 80 large eggs at Ksh 15 each. Find the weighted mean price of the eggs (2 marks).

c) A country's GDP growth in six consecutive years was 10%, 8.5%, 11.2%, 9.7%, -2.1% and 3.4%. Find the geometric mean GDP growth rate (2 marks)

d) An agribusiness firm intends to promote its new products through giving gifts to its potential customers. How many unique gift packs, each containing 3 different products, can the firm make from its portfolio of 8 products? (2 marks)

e) The following data shows the number of dairy goats kept by a sample of farmers: 3, 2, 4, 2, 3, 5 and 35. Show why you may not use the following as measures to summarize the data.
   i) Arithmetic mean (2 marks)
   ii) Mode (2 marks)

f) The table below shows average weekly household expenditures from a recent survey. Present the data in a pie chart (5 marks)

| Expenditure item | Milk | Sugar | Maize | Beef | Vegetables |
|---|---|---|---|---|---|
| Amount spent (KSh) | 600 | 75 | 145 | 450 | 180 |

g) The weight of a packet of maize seeds follows a normal distribution with a mean of 2.0kg and standard deviation of 0.075 kg. Find the probability that a random packet weighs:
   i. More than 2.105 kg (2 marks)
   ii. Between 1.855 and 2.107 kg (3 marks)

**Question 2 (20 Marks)**

a) The data below shows sales revenue at each level of advertising cost incurred by Kilimo Ltd.

| Advertising costs (Ksh million) | 2 | 1 | 3 | 4 |
|---|---|---|---|---|
| Sales revenue (Ksh million) | 7 | 3 | 8 | 10 |

   i) Compute the regression equation for estimating the relationship between sales revenue and advertising budget (8 marks)
   ii) Use the equation in (i) above to predict sales revenue for an advertisement budget of KSh 12 million (2 marks)

b) A researcher assessing the age of coffee farmers in three counties obtained the following data. Test for the difference in mean farmer age across the counties (10 marks)

| Month | County A | County B | County C |
|---|---|---|---|
| January | 55 | 66 | 47 |
| February | 54 | 76 | 51 |
| March | 59 | 67 | 46 |
| April | 56 | 71 | 48 |

**Question 3 (20 Marks)**

The frequency distribution below shows the number of employees in a sample of farms.

| No. of workers | 2 up to 6 | 6 up to 10 | 10 up to 14 | 14 up to 18 | 18 up to 22 | 22 up to 26 | 26 up to 30 | 30 up to 34 |
|---|---|---|---|---|---|---|---|---|
| Frequency | 8 | 11 | 23 | 38 | 45 | 32 | 19 | 4 |

a) Calculate the:
   i. Median (4 marks)
   ii. Arithmetic mean (4 marks)
   iii. Standard deviation (5 marks)

b) A box contains 15 good oranges and 5 rotten ones. Three oranges are to be drawn sequentially from the box randomly without replacement. Using a probability tree, compute the probability that:

i. All oranges drawn will be rotten (3 marks)

ii. At least one orange will be good (4 marks)

**Question4 (20 Marks)**

a) An exporter of cut flowers claims that roses from your two farms are not cut to the same length. As the production manager you sample 34 flower stems from one farm and 42 stems from the second farm and obtain mean stem lengths of 42.5cm and 40.8cm respectively. The population standard deviation of farm1 stems is 2.3cm while that of farm2 stems is 1.9cm. Show whether you find the exporter's claim statistically justified (8 marks)

b) The marketing manager of Maziwa Ltd is interested in knowing monthly demand for milk produced by their firm. A sample of customers reveals the following quantities (litres) purchased per customer.

| | | | | |
|---|---|---|---|---|
| 48 | 42 | 46 | 53 | 23 |
| 37 | 52 | 48 | 50 | 46 |
| 49 | 21 | 51 | 52 | 59 |

i. What is the best estimate of the population mean (2 marks)

ii. Determine a 95 percent confidence interval for the mean (8 marks)

iii. Explain whether the manager can reasonably conclude that the population mean is Ksh 60? (2 marks)

**Question5 (20 Marks)**

a) Workers at ABC Company have complained that their overtime hours worked exceeded the 5 hours for which the company paid them. The management took a sample of 105 workers and found the average overtime hours worked in the previous week was 7.8, with standard deviation 4.1 hours. Test the validity of the workers' complaint (10 marks)

b) The earnings per share (KSh) for a sample of 12 listed companies for the year 2017 were: 16.4, 0.1, 3.5, 0.4, 8.9, 10.1, 1.2, 6.4, 1.1, 1.5, 7.8, 3.2

i) Find the interquartile range ( 7 marks)

ii) Using the mean and the median, comment on the symmetry of the data (3 marks)

# B.1 Areas under the Normal Curve

Example:

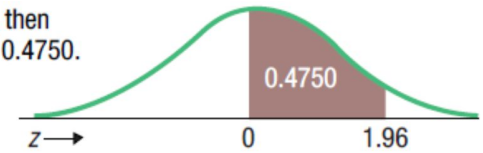

If $z = 1.96$, then
$P(0 \text{ to } z) = 0.4750$.

| z | 0.00 | 0.01 | 0.02 | 0.03 | 0.04 | 0.05 | 0.06 | 0.07 | 0.08 | 0.09 |
|---|---|---|---|---|---|---|---|---|---|---|
| 0.0 | 0.0000 | 0.0040 | 0.0080 | 0.0120 | 0.0160 | 0.0199 | 0.0239 | 0.0279 | 0.0319 | 0.0359 |
| 0.1 | 0.0398 | 0.0438 | 0.0478 | 0.0517 | 0.0557 | 0.0596 | 0.0636 | 0.0675 | 0.0714 | 0.0753 |
| 0.2 | 0.0793 | 0.0832 | 0.0871 | 0.0910 | 0.0948 | 0.0987 | 0.1026 | 0.1064 | 0.1103 | 0.1141 |
| 0.3 | 0.1179 | 0.1217 | 0.1255 | 0.1293 | 0.1331 | 0.1368 | 0.1406 | 0.1443 | 0.1480 | 0.1517 |
| 0.4 | 0.1554 | 0.1591 | 0.1628 | 0.1664 | 0.1700 | 0.1736 | 0.1772 | 0.1808 | 0.1844 | 0.1879 |
| 0.5 | 0.1915 | 0.1950 | 0.1985 | 0.2019 | 0.2054 | 0.2088 | 0.2123 | 0.2157 | 0.2190 | 0.2224 |
| 0.6 | 0.2257 | 0.2291 | 0.2324 | 0.2357 | 0.2389 | 0.2422 | 0.2454 | 0.2486 | 0.2517 | 0.2549 |
| 0.7 | 0.2580 | 0.2611 | 0.2642 | 0.2673 | 0.2704 | 0.2734 | 0.2764 | 0.2794 | 0.2823 | 0.2852 |
| 0.8 | 0.2881 | 0.2910 | 0.2939 | 0.2967 | 0.2995 | 0.3023 | 0.3051 | 0.3078 | 0.3106 | 0.3133 |
| 0.9 | 0.3159 | 0.3186 | 0.3212 | 0.3238 | 0.3264 | 0.3289 | 0.3315 | 0.3340 | 0.3365 | 0.3389 |
| 1.0 | 0.3413 | 0.3438 | 0.3461 | 0.3485 | 0.3508 | 0.3531 | 0.3554 | 0.3577 | 0.3599 | 0.3621 |
| 1.1 | 0.3643 | 0.3665 | 0.3686 | 0.3708 | 0.3729 | 0.3749 | 0.3770 | 0.3790 | 0.3810 | 0.3830 |
| 1.2 | 0.3849 | 0.3869 | 0.3888 | 0.3907 | 0.3925 | 0.3944 | 0.3962 | 0.3980 | 0.3997 | 0.4015 |
| 1.3 | 0.4032 | 0.4049 | 0.4066 | 0.4082 | 0.4099 | 0.4115 | 0.4131 | 0.4147 | 0.4162 | 0.4177 |
| 1.4 | 0.4192 | 0.4207 | 0.4222 | 0.4236 | 0.4251 | 0.4265 | 0.4279 | 0.4292 | 0.4306 | 0.4319 |
| 1.5 | 0.4332 | 0.4345 | 0.4357 | 0.4370 | 0.4382 | 0.4394 | 0.4406 | 0.4418 | 0.4429 | 0.4441 |
| 1.6 | 0.4452 | 0.4463 | 0.4474 | 0.4484 | 0.4495 | 0.4505 | 0.4515 | 0.4525 | 0.4535 | 0.4545 |
| 1.7 | 0.4554 | 0.4564 | 0.4573 | 0.4582 | 0.4591 | 0.4599 | 0.4608 | 0.4616 | 0.4625 | 0.4633 |
| 1.8 | 0.4641 | 0.4649 | 0.4656 | 0.4664 | 0.4671 | 0.4678 | 0.4686 | 0.4693 | 0.4699 | 0.4706 |
| 1.9 | 0.4713 | 0.4719 | 0.4726 | 0.4732 | 0.4738 | 0.4744 | 0.4750 | 0.4756 | 0.4761 | 0.4767 |
| 2.0 | 0.4772 | 0.4778 | 0.4783 | 0.4788 | 0.4793 | 0.4798 | 0.4803 | 0.4808 | 0.4812 | 0.4817 |
| 2.1 | 0.4821 | 0.4826 | 0.4830 | 0.4834 | 0.4838 | 0.4842 | 0.4846 | 0.4850 | 0.4854 | 0.4857 |
| 2.2 | 0.4861 | 0.4864 | 0.4868 | 0.4871 | 0.4875 | 0.4878 | 0.4881 | 0.4884 | 0.4887 | 0.4890 |
| 2.3 | 0.4893 | 0.4896 | 0.4898 | 0.4901 | 0.4904 | 0.4906 | 0.4909 | 0.4911 | 0.4913 | 0.4916 |
| 2.4 | 0.4918 | 0.4920 | 0.4922 | 0.4925 | 0.4927 | 0.4929 | 0.4931 | 0.4932 | 0.4934 | 0.4936 |
| 2.5 | 0.4938 | 0.4940 | 0.4941 | 0.4943 | 0.4945 | 0.4946 | 0.4948 | 0.4949 | 0.4951 | 0.4952 |
| 2.6 | 0.4953 | 0.4955 | 0.4956 | 0.4957 | 0.4959 | 0.4960 | 0.4961 | 0.4962 | 0.4963 | 0.4964 |
| 2.7 | 0.4965 | 0.4966 | 0.4967 | 0.4968 | 0.4969 | 0.4970 | 0.4971 | 0.4972 | 0.4973 | 0.4974 |
| 2.8 | 0.4974 | 0.4975 | 0.4976 | 0.4977 | 0.4977 | 0.4978 | 0.4979 | 0.4979 | 0.4980 | 0.4981 |
| 2.9 | 0.4981 | 0.4982 | 0.4982 | 0.4983 | 0.4984 | 0.4984 | 0.4985 | 0.4985 | 0.4986 | 0.4986 |
| 3.0 | 0.4987 | 0.4987 | 0.4987 | 0.4988 | 0.4988 | 0.4989 | 0.4989 | 0.4989 | 0.4990 | 0.4990 |

# B.2 Student's *t* Distribution

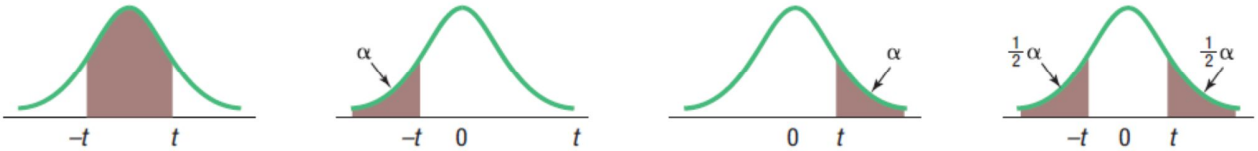


Confidence interval | Left-tailed test | Right-tailed test | Two-tailed test

| | Confidence Intervals, *c* | | | | | |
|---|---|---|---|---|---|---|
| | 80% | 90% | 95% | 98% | 99% | 99.9% |
| | Level of Significance for One-Tailed Test, α | | | | | |
| *df* | 0.10 | 0.05 | 0.025 | 0.01 | 0.005 | 0.0005 |
| | Level of Significance for Two-Tailed Test, α | | | | | |
| | 0.20 | 0.10 | 0.05 | 0.02 | 0.01 | 0.001 |
| 1 | 3.078 | 6.314 | 12.706 | 31.821 | 63.657 | 636.619 |
| 2 | 1.886 | 2.920 | 4.303 | 6.965 | 9.925 | 31.599 |
| 3 | 1.638 | 2.353 | 3.182 | 4.541 | 5.841 | 12.924 |
| 4 | 1.533 | 2.132 | 2.776 | 3.747 | 4.604 | 8.610 |
| 5 | 1.476 | 2.015 | 2.571 | 3.365 | 4.032 | 6.869 |
| 6 | 1.440 | 1.943 | 2.447 | 3.143 | 3.707 | 5.959 |
| 7 | 1.415 | 1.895 | 2.365 | 2.998 | 3.499 | 5.408 |
| 8 | 1.397 | 1.860 | 2.306 | 2.896 | 3.355 | 5.041 |
| 9 | 1.383 | 1.833 | 2.262 | 2.821 | 3.250 | 4.781 |
| 10 | 1.372 | 1.812 | 2.228 | 2.764 | 3.169 | 4.587 |
| 11 | 1.363 | 1.796 | 2.201 | 2.718 | 3.106 | 4.437 |
| 12 | 1.356 | 1.782 | 2.179 | 2.681 | 3.055 | 4.318 |
| 13 | 1.350 | 1.771 | 2.160 | 2.650 | 3.012 | 4.221 |
| 14 | 1.345 | 1.761 | 2.145 | 2.624 | 2.977 | 4.140 |
| 15 | 1.341 | 1.753 | 2.131 | 2.602 | 2.947 | 4.073 |
| 16 | 1.337 | 1.746 | 2.120 | 2.583 | 2.921 | 4.015 |
| 17 | 1.333 | 1.740 | 2.110 | 2.567 | 2.898 | 3.965 |
| 18 | 1.330 | 1.734 | 2.101 | 2.552 | 2.878 | 3.922 |
| 19 | 1.328 | 1.729 | 2.093 | 2.539 | 2.861 | 3.883 |
| 20 | 1.325 | 1.725 | 2.086 | 2.528 | 2.845 | 3.850 |
| 21 | 1.323 | 1.721 | 2.080 | 2.518 | 2.831 | 3.819 |
| 22 | 1.321 | 1.717 | 2.074 | 2.508 | 2.819 | 3.792 |
| 23 | 1.319 | 1.714 | 2.069 | 2.500 | 2.807 | 3.768 |
| 24 | 1.318 | 1.711 | 2.064 | 2.492 | 2.797 | 3.745 |
| 25 | 1.316 | 1.708 | 2.060 | 2.485 | 2.787 | 3.725 |
| 26 | 1.315 | 1.706 | 2.056 | 2.479 | 2.779 | 3.707 |
| 27 | 1.314 | 1.703 | 2.052 | 2.473 | 2.771 | 3.690 |
| 28 | 1.313 | 1.701 | 2.048 | 2.467 | 2.763 | 3.674 |
| 29 | 1.311 | 1.699 | 2.045 | 2.462 | 2.756 | 3.659 |
| 30 | 1.310 | 1.697 | 2.042 | 2.457 | 2.750 | 3.646 |
| 31 | 1.309 | 1.696 | 2.040 | 2.453 | 2.744 | 3.633 |
| 32 | 1.309 | 1.694 | 2.037 | 2.449 | 2.738 | 3.622 |
| 33 | 1.308 | 1.692 | 2.035 | 2.445 | 2.733 | 3.611 |
| 34 | 1.307 | 1.691 | 2.032 | 2.441 | 2.728 | 3.601 |
| 35 | 1.306 | 1.690 | 2.030 | 2.438 | 2.724 | 3.591 |

| | Confidence Intervals, *c* | | | | | |
|---|---|---|---|---|---|---|
| | 80% | 90% | 95% | 98% | 99% | 99.9% |
| | Level of Significance for One-Tailed Test, α | | | | | |
| *df* | 0.10 | 0.05 | 0.025 | 0.01 | 0.005 | 0.0005 |
| | Level of Significance for Two-Tailed Test, α | | | | | |
| | 0.20 | 0.10 | 0.05 | 0.02 | 0.01 | 0.001 |
| 36 | 1.306 | 1.688 | 2.028 | 2.434 | 2.719 | 3.582 |
| 37 | 1.305 | 1.687 | 2.026 | 2.431 | 2.715 | 3.574 |
| 38 | 1.304 | 1.686 | 2.024 | 2.429 | 2.712 | 3.566 |
| 39 | 1.304 | 1.685 | 2.023 | 2.426 | 2.708 | 3.558 |
| 40 | 1.303 | 1.684 | 2.021 | 2.423 | 2.704 | 3.551 |
| 41 | 1.303 | 1.683 | 2.020 | 2.421 | 2.701 | 3.544 |
| 42 | 1.302 | 1.682 | 2.018 | 2.418 | 2.698 | 3.538 |
| 43 | 1.302 | 1.681 | 2.017 | 2.416 | 2.695 | 3.532 |
| 44 | 1.301 | 1.680 | 2.015 | 2.414 | 2.692 | 3.526 |
| 45 | 1.301 | 1.679 | 2.014 | 2.412 | 2.690 | 3.520 |
| 46 | 1.300 | 1.679 | 2.013 | 2.410 | 2.687 | 3.515 |
| 47 | 1.300 | 1.678 | 2.012 | 2.408 | 2.685 | 3.510 |
| 48 | 1.299 | 1.677 | 2.011 | 2.407 | 2.682 | 3.505 |
| 49 | 1.299 | 1.677 | 2.010 | 2.405 | 2.680 | 3.500 |
| 50 | 1.299 | 1.676 | 2.009 | 2.403 | 2.678 | 3.496 |
| 51 | 1.298 | 1.675 | 2.008 | 2.402 | 2.676 | 3.492 |
| 52 | 1.298 | 1.675 | 2.007 | 2.400 | 2.674 | 3.488 |
| 53 | 1.298 | 1.674 | 2.006 | 2.399 | 2.672 | 3.484 |
| 54 | 1.297 | 1.674 | 2.005 | 2.397 | 2.670 | 3.480 |
| 55 | 1.297 | 1.673 | 2.004 | 2.396 | 2.668 | 3.476 |
| 56 | 1.297 | 1.673 | 2.003 | 2.395 | 2.667 | 3.473 |
| 57 | 1.297 | 1.672 | 2.002 | 2.394 | 2.665 | 3.470 |
| 58 | 1.296 | 1.672 | 2.002 | 2.392 | 2.663 | 3.466 |
| 59 | 1.296 | 1.671 | 2.001 | 2.391 | 2.662 | 3.463 |
| 60 | 1.296 | 1.671 | 2.000 | 2.390 | 2.660 | 3.460 |
| 61 | 1.296 | 1.670 | 2.000 | 2.389 | 2.659 | 3.457 |
| 62 | 1.295 | 1.670 | 1.999 | 2.388 | 2.657 | 3.454 |
| 63 | 1.295 | 1.669 | 1.998 | 2.387 | 2.656 | 3.452 |
| 64 | 1.295 | 1.669 | 1.998 | 2.386 | 2.655 | 3.449 |
| 65 | 1.295 | 1.669 | 1.997 | 2.385 | 2.654 | 3.447 |
| 66 | 1.295 | 1.668 | 1.997 | 2.384 | 2.652 | 3.444 |
| 67 | 1.294 | 1.668 | 1.996 | 2.383 | 2.651 | 3.442 |
| 68 | 1.294 | 1.668 | 1.995 | 2.382 | 2.650 | 3.439 |
| 69 | 1.294 | 1.667 | 1.995 | 2.382 | 2.649 | 3.437 |
| 70 | 1.294 | 1.667 | 1.994 | 2.381 | 2.648 | 3.435 |

# B.4 Critical Values of the *F* Distribution at a 5 Percent Level of Significance

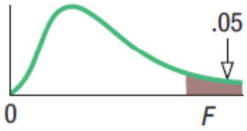


| Degrees of Freedom for the Denominator | Degrees of Freedom for the Numerator | | | | | | | | | | | | | | | |
|---|---|---|---|---|---|---|---|---|---|---|---|---|---|---|---|---|
| | 1 | 2 | 3 | 4 | 5 | 6 | 7 | 8 | 9 | 10 | 12 | 15 | 20 | 24 | 30 | 40 |
| 1 | 161 | 200 | 216 | 225 | 230 | 234 | 237 | 239 | 241 | 242 | 244 | 246 | 248 | 249 | 250 | 251 |
| 2 | 18.5 | 19.0 | 19.2 | 19.2 | 19.3 | 19.3 | 19.4 | 19.4 | 19.4 | 19.4 | 19.4 | 19.4 | 19.4 | 19.5 | 19.5 | 19.5 |
| 3 | 10.1 | 9.55 | 9.28 | 9.12 | 9.01 | 8.94 | 8.89 | 8.85 | 8.81 | 8.79 | 8.74 | 8.70 | 8.66 | 8.64 | 8.62 | 8.59 |
| 4 | 7.71 | 6.94 | 6.59 | 6.39 | 6.26 | 6.16 | 6.09 | 6.04 | 6.00 | 5.96 | 5.91 | 5.86 | 5.80 | 5.77 | 5.75 | 5.72 |
| 5 | 6.61 | 5.79 | 5.41 | 5.19 | 5.05 | 4.95 | 4.88 | 4.82 | 4.77 | 4.74 | 4.68 | 4.62 | 4.56 | 4.53 | 4.50 | 4.46 |
| 6 | 5.99 | 5.14 | 4.76 | 4.53 | 4.39 | 4.28 | 4.21 | 4.15 | 4.10 | 4.06 | 4.00 | 3.94 | 3.87 | 3.84 | 3.81 | 3.77 |
| 7 | 5.59 | 4.74 | 4.35 | 4.12 | 3.97 | 3.87 | 3.79 | 3.73 | 3.68 | 3.64 | 3.57 | 3.51 | 3.44 | 3.41 | 3.38 | 3.34 |
| 8 | 5.32 | 4.46 | 4.07 | 3.84 | 3.69 | 3.58 | 3.50 | 3.44 | 3.39 | 3.35 | 3.28 | 3.22 | 3.15 | 3.12 | 3.08 | 3.04 |
| 9 | 5.12 | 4.26 | 3.86 | 3.63 | 3.48 | 3.37 | 3.29 | 3.23 | 3.18 | 3.14 | 3.07 | 3.01 | 2.94 | 2.90 | 2.86 | 2.83 |
| 10 | 4.96 | 4.10 | 3.71 | 3.48 | 3.33 | 3.22 | 3.14 | 3.07 | 3.02 | 2.98 | 2.91 | 2.85 | 2.77 | 2.74 | 2.70 | 2.66 |
| 11 | 4.84 | 3.98 | 3.59 | 3.36 | 3.20 | 3.09 | 3.01 | 2.95 | 2.90 | 2.85 | 2.79 | 2.72 | 2.65 | 2.61 | 2.57 | 2.53 |
| 12 | 4.75 | 3.89 | 3.49 | 3.26 | 3.11 | 3.00 | 2.91 | 2.85 | 2.80 | 2.75 | 2.69 | 2.62 | 2.54 | 2.51 | 2.47 | 2.43 |
| 13 | 4.67 | 3.81 | 3.41 | 3.18 | 3.03 | 2.92 | 2.83 | 2.77 | 2.71 | 2.67 | 2.60 | 2.53 | 2.46 | 2.42 | 2.38 | 2.34 |
| 14 | 4.60 | 3.74 | 3.34 | 3.11 | 2.96 | 2.85 | 2.76 | 2.70 | 2.65 | 2.60 | 2.53 | 2.46 | 2.39 | 2.35 | 2.31 | 2.27 |
| 15 | 4.54 | 3.68 | 3.29 | 3.06 | 2.90 | 2.79 | 2.71 | 2.64 | 2.59 | 2.54 | 2.48 | 2.40 | 2.33 | 2.29 | 2.25 | 2.20 |
| 16 | 4.49 | 3.63 | 3.24 | 3.01 | 2.85 | 2.74 | 2.66 | 2.59 | 2.54 | 2.49 | 2.42 | 2.35 | 2.28 | 2.24 | 2.19 | 2.15 |
| 17 | 4.45 | 3.59 | 3.20 | 2.96 | 2.81 | 2.70 | 2.61 | 2.55 | 2.49 | 2.45 | 2.38 | 2.31 | 2.23 | 2.19 | 2.15 | 2.10 |
| 18 | 4.41 | 3.55 | 3.16 | 2.93 | 2.77 | 2.66 | 2.58 | 2.51 | 2.46 | 2.41 | 2.34 | 2.27 | 2.19 | 2.15 | 2.11 | 2.06 |
| 19 | 4.38 | 3.52 | 3.13 | 2.90 | 2.74 | 2.63 | 2.54 | 2.48 | 2.42 | 2.38 | 2.31 | 2.23 | 2.16 | 2.11 | 2.07 | 2.03 |
| 20 | 4.35 | 3.49 | 3.10 | 2.87 | 2.71 | 2.60 | 2.51 | 2.45 | 2.39 | 2.35 | 2.28 | 2.20 | 2.12 | 2.08 | 2.04 | 1.99 |
| 21 | 4.32 | 3.47 | 3.07 | 2.84 | 2.68 | 2.57 | 2.49 | 2.42 | 2.37 | 2.32 | 2.25 | 2.18 | 2.10 | 2.05 | 2.01 | 1.96 |
| 22 | 4.30 | 3.44 | 3.05 | 2.82 | 2.66 | 2.55 | 2.46 | 2.40 | 2.34 | 2.30 | 2.23 | 2.15 | 2.07 | 2.03 | 1.98 | 1.94 |
| 23 | 4.28 | 3.42 | 3.03 | 2.80 | 2.64 | 2.53 | 2.44 | 2.37 | 2.32 | 2.27 | 2.20 | 2.13 | 2.05 | 2.01 | 1.96 | 1.91 |
| 24 | 4.26 | 3.40 | 3.01 | 2.78 | 2.62 | 2.51 | 2.42 | 2.36 | 2.30 | 2.25 | 2.18 | 2.11 | 2.03 | 1.98 | 1.94 | 1.89 |
| 25 | 4.24 | 3.39 | 2.99 | 2.76 | 2.60 | 2.49 | 2.40 | 2.34 | 2.28 | 2.24 | 2.16 | 2.09 | 2.01 | 1.96 | 1.92 | 1.87 |
| 30 | 4.17 | 3.32 | 2.92 | 2.69 | 2.53 | 2.42 | 2.33 | 2.27 | 2.21 | 2.16 | 2.09 | 2.01 | 1.93 | 1.89 | 1.84 | 1.79 |
| 40 | 4.08 | 3.23 | 2.84 | 2.61 | 2.45 | 2.34 | 2.25 | 2.18 | 2.12 | 2.08 | 2.00 | 1.92 | 1.84 | 1.79 | 1.74 | 1.69 |
| 60 | 4.00 | 3.15 | 2.76 | 2.53 | 2.37 | 2.25 | 2.17 | 2.10 | 2.04 | 1.99 | 1.92 | 1.84 | 1.75 | 1.70 | 1.65 | 1.59 |
| 120 | 3.92 | 3.07 | 2.68 | 2.45 | 2.29 | 2.18 | 2.09 | 2.02 | 1.96 | 1.91 | 1.83 | 1.75 | 1.66 | 1.61 | 1.55 | 1.50 |
| ∞ | 3.84 | 3.00 | 2.60 | 2.37 | 2.21 | 2.10 | 2.01 | 1.94 | 1.88 | 1.83 | 1.75 | 1.67 | 1.57 | 1.52 | 1.46 | 1.39 |